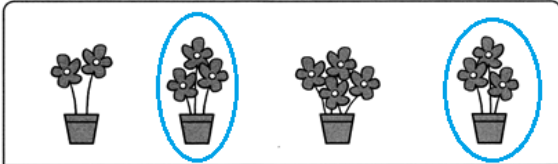





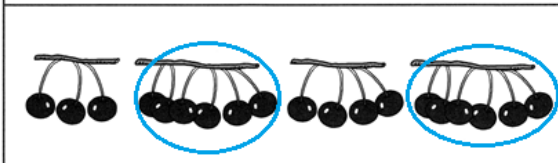
Solucionario:

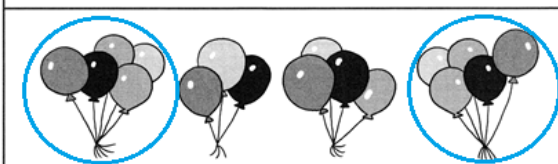
Exercise 3 Counting and Comparing

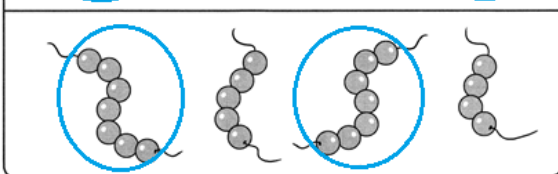
1. Circle the two sets that have the same number of things.

a) 

b) 


c) 

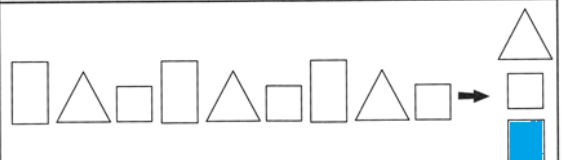
d) 

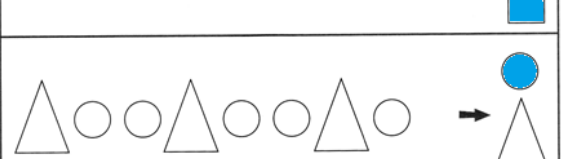
e) 

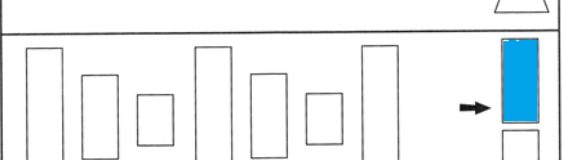
Exercise 4 Making Patterns and Shapes

1. Study each pattern.
Color the shape that comes next.

a) 

b) 

c) 

d) 

e) 